Name: _____

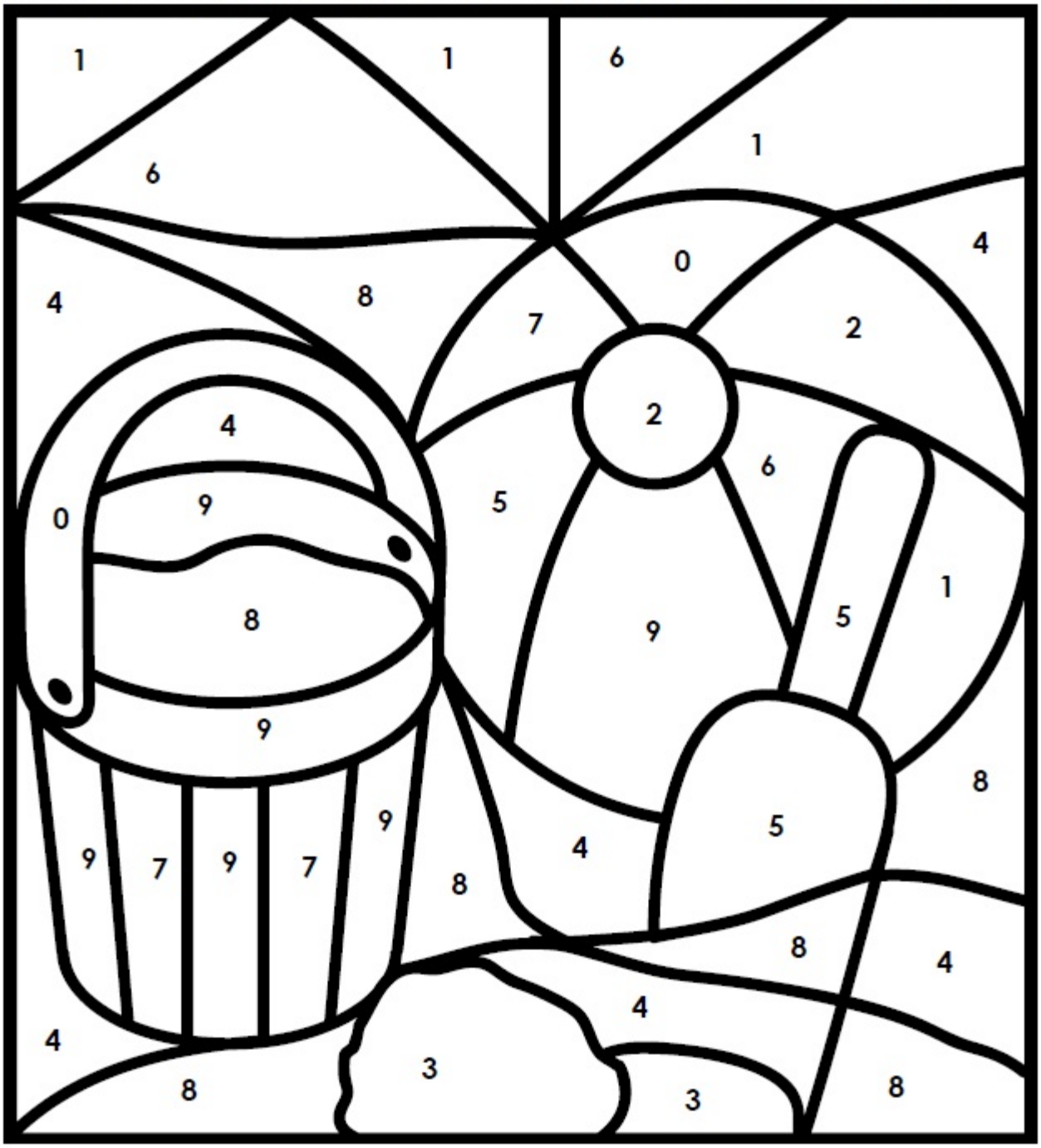

Write the sum for each addition fact. Then, color according to the key at the bottom.

| | | | |
|---|---|---|---|
| Tan | 4, 8 | Purple | 0 |
| Grey | 3 | Green | 2 |
| Blue | 1, 6 | Orange | 5 |
| Red | 9 | Yellow | 7 |

Downloaded from https://coloringnation.com/page/1980633