Find the shaded fraction or equivalent fraction in each section. Use the color code to color each section.

Name: _____

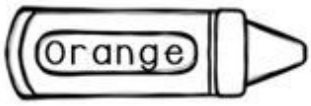

$\frac{1}{2}$

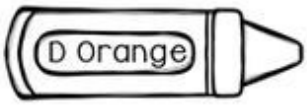

$\frac{1}{3}$

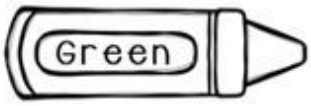

$\frac{1}{4}$

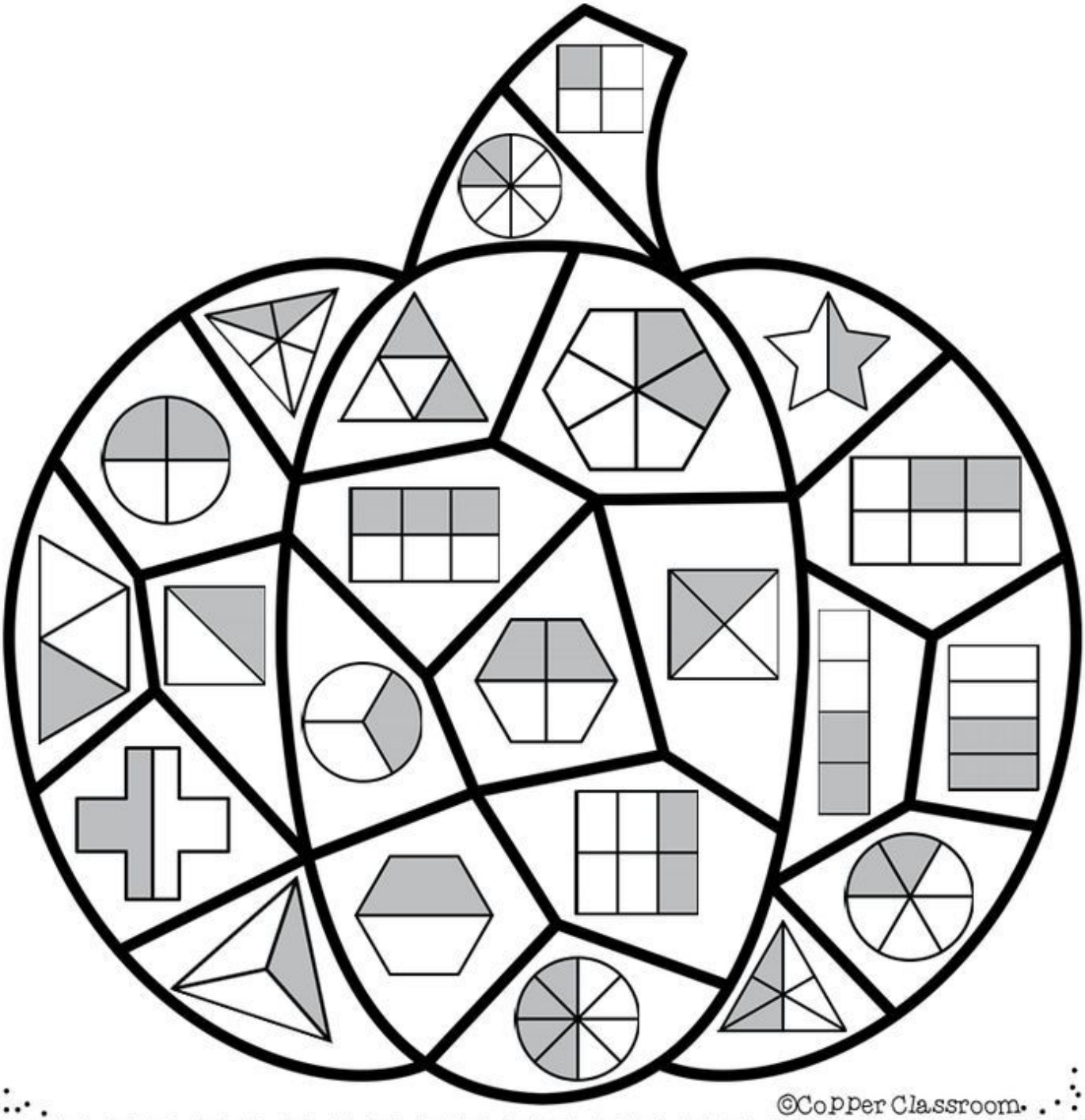

©Copper Classroom

Downloaded from https://coloringnation.com/page/1963999